Name: _____ Date: _____

Fraction of a Whole Check-in

Write the **shaded** fraction of each shape below.

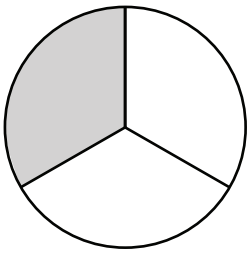

$\frac{\square}{\square}$

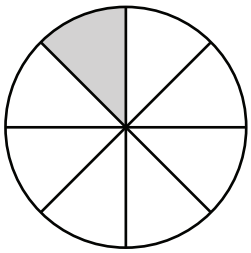

$\frac{\square}{\square}$

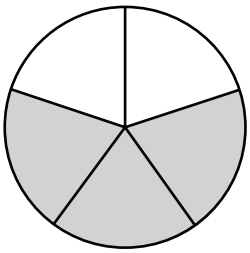

$\frac{\square}{\square}$

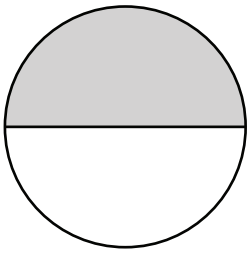

$\frac{\square}{\square}$

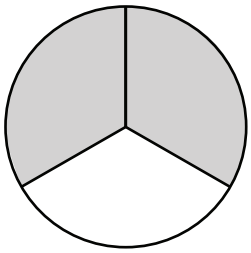

$\frac{\square}{\square}$

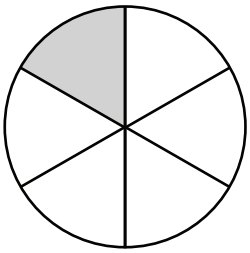

$\frac{\square}{\square}$

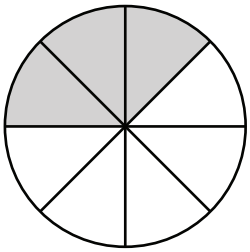

$\frac{\square}{\square}$

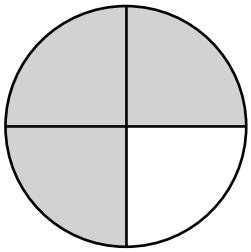

$\frac{\square}{\square}$

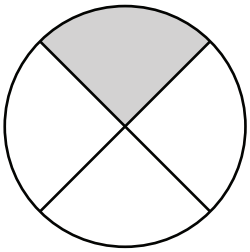

$\frac{\square}{\square}$

education.com

Copyright © 2018 Education.com LLC All Rights Reserved
More worksheets at www.education.com/worksheets