Visual Representations of Percentages

Aim: I can recognise a percentage relates to 'number of parts per hundred'.

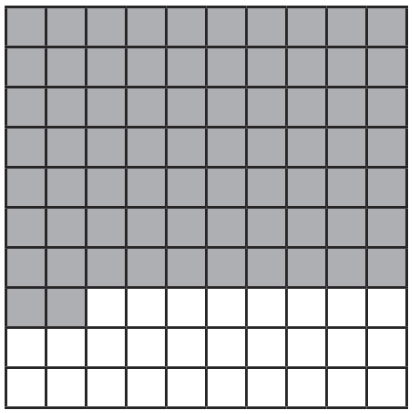

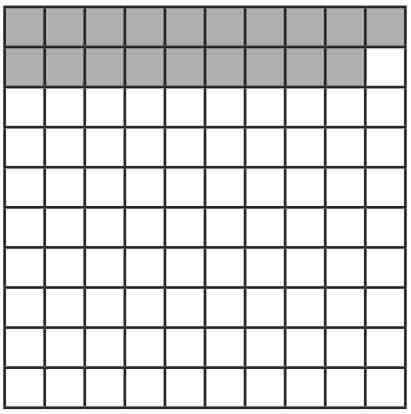

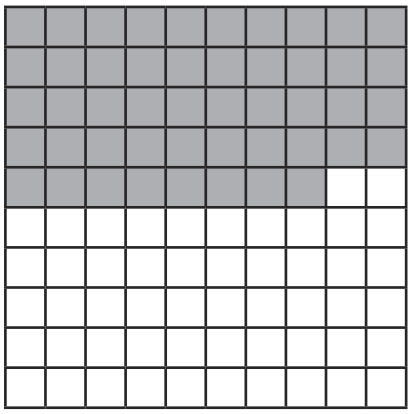

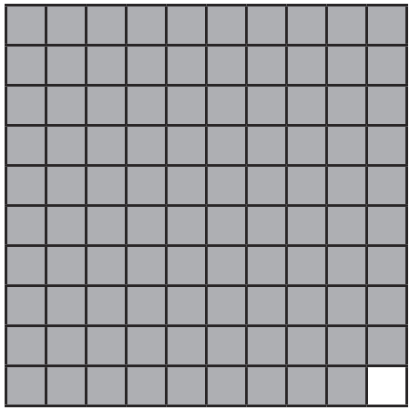

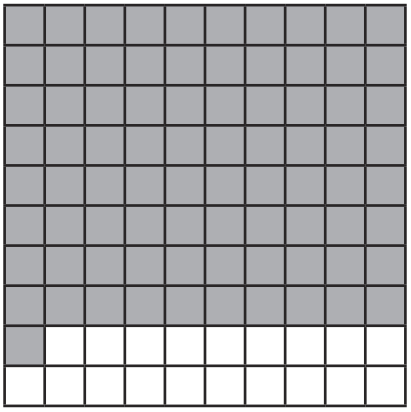

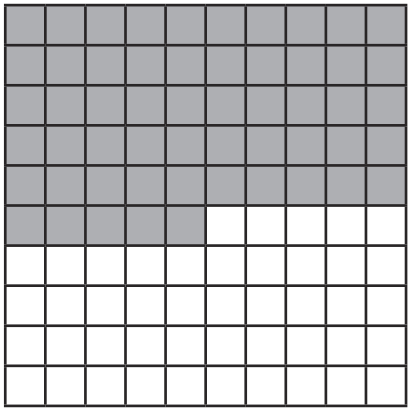

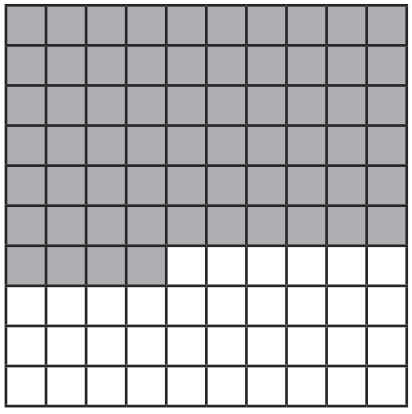

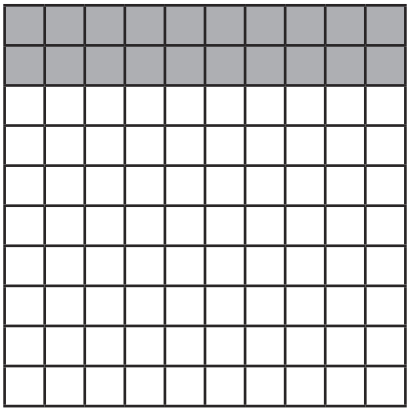

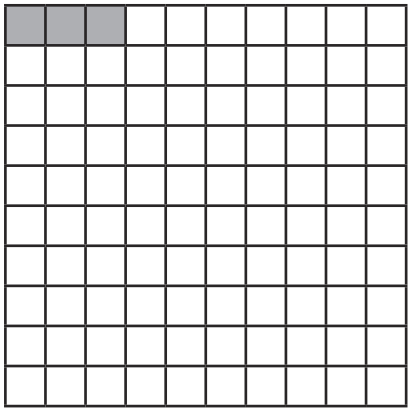

Write the percentage represented by the following:

Visual Representations of Percentages

Aim: I can recognise a percentage relates to 'number of parts per hundred'.

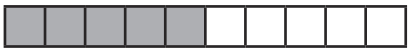

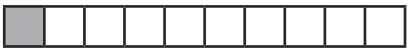

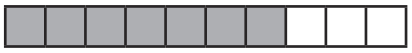

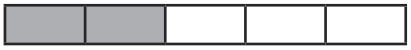

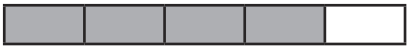

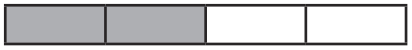

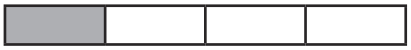

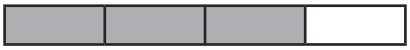

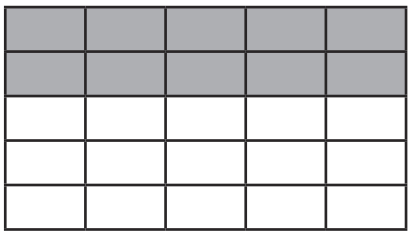

Write the percentage represented by the following: