Unit Award Scheme-

111704 MATHS: MONEY (UNIT 1)

In successfully completing this unit, the Learner will have		Evidence needed
demonstrated the ability to		
1	recognise 1p, 2p, 5p, 10p, 20p, 50p, £1 and £2 coins	Student completed work
2	recognise £5, £10, and £20 notes	Student completed work
3	use coins in a real life situation	Student completed work
4	use notes in a real life situation	Student completed work
5	compare the physical size of coins.	Student completed work

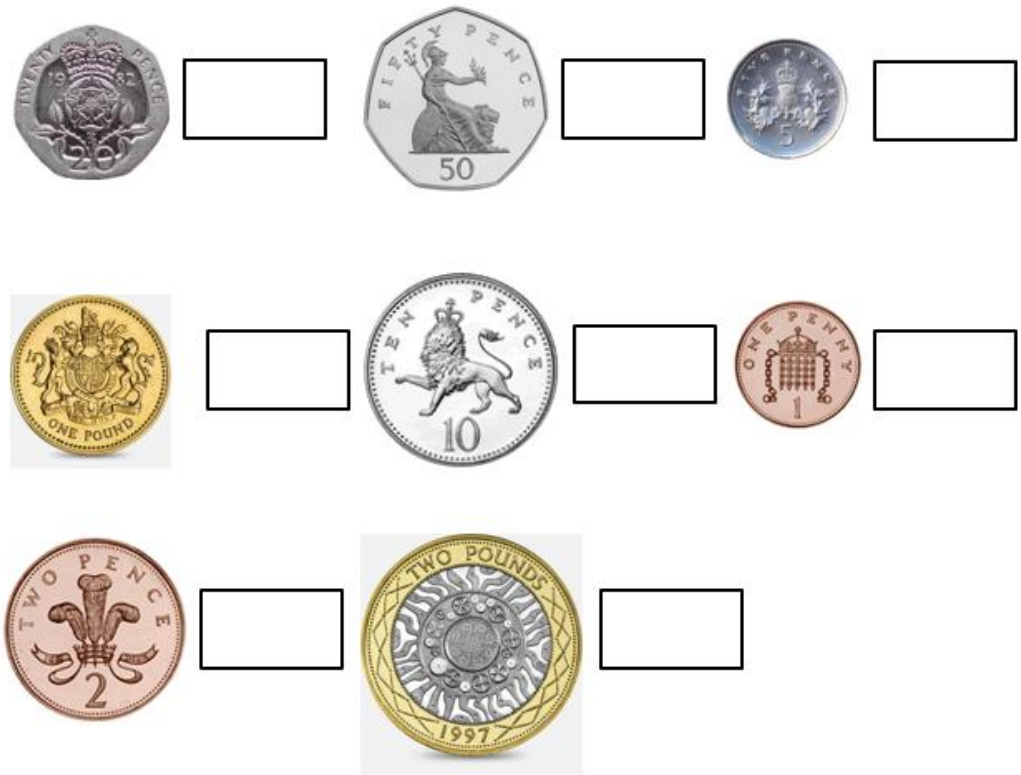

1	recognise 1p, 2p, 5p, 10p, 20p, 50p, £1 and £2 coins

- Which is the most valuable coin?
- What is the least valuable coin?

2	recognise £5, £10, and £20 notes

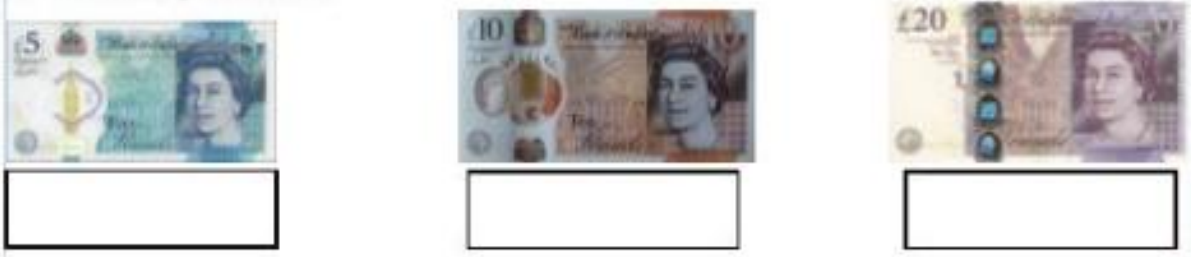

Write the value of the notes.

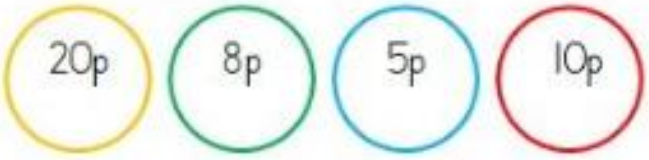

Which is the odd one out?

3	use coins in a real life situation

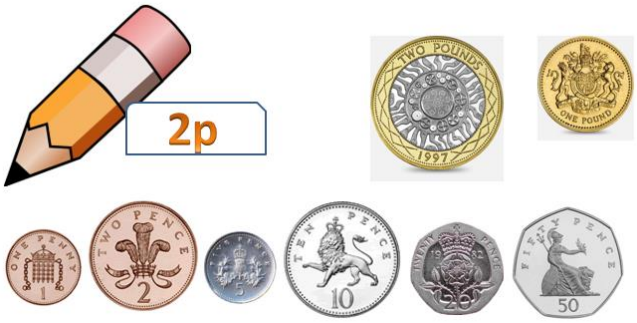

- Which coin should I use?

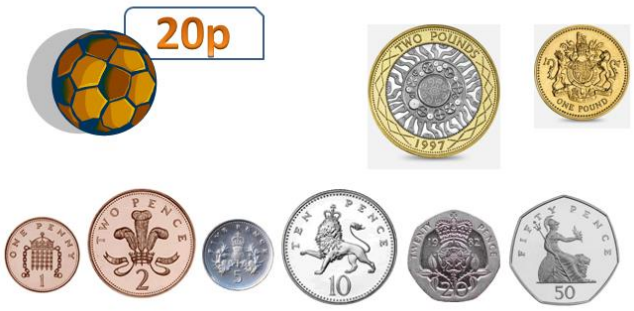

- Which coin should I use?

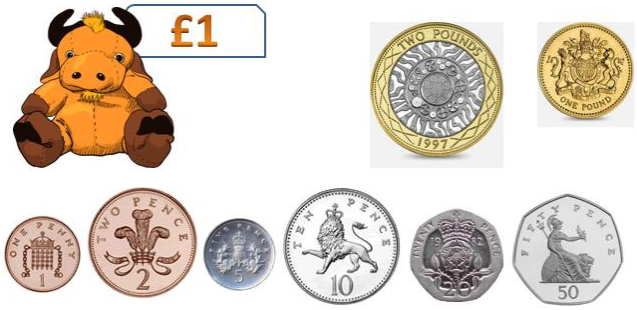

- Which coin should I use?

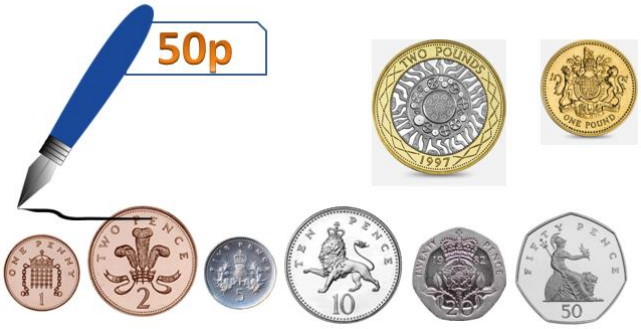

- Which coin should I use?

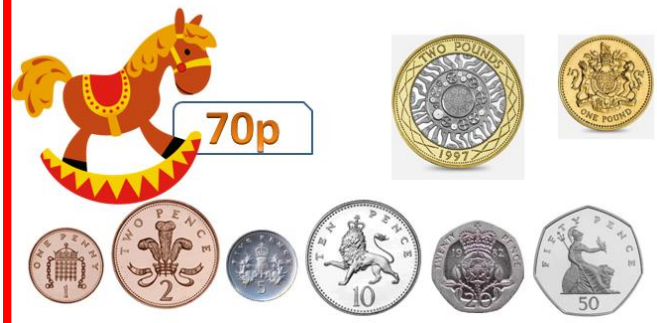

- How can I pay for the rocking horse?

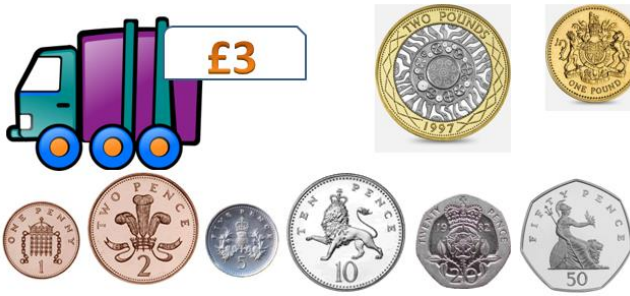

- How can I pay for the truck?

4	use notes in a real life situation

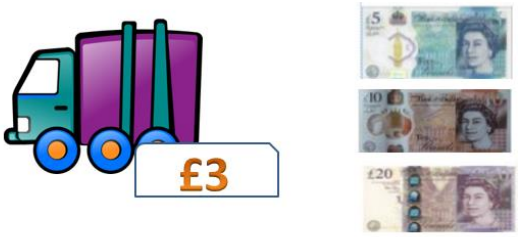

- What note would I use to pay for the truck?

- Could you work out the change you would receive from using that note?

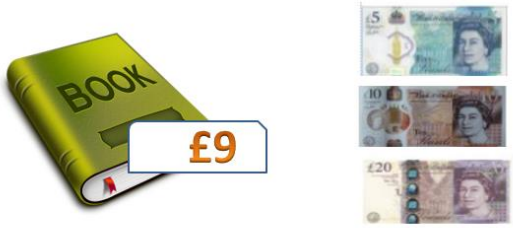

- What note would I use to pay for the book?

- Could you work out the change you would receive from using that note?

5	compare the physical size of coins.

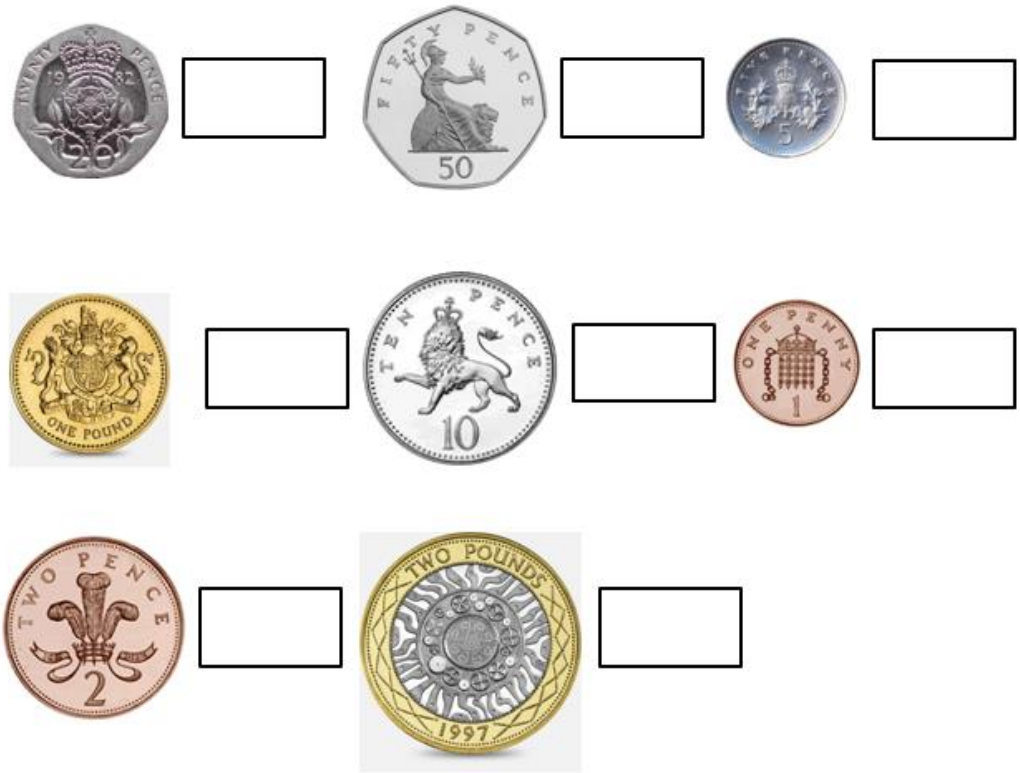

Measure with a ruler the size of the coins in real life- If you do not have one of these coins at home. Can you research this online?